日付　　年　　月　　日（　　）

問題　合計いくらになるでしょう？

①

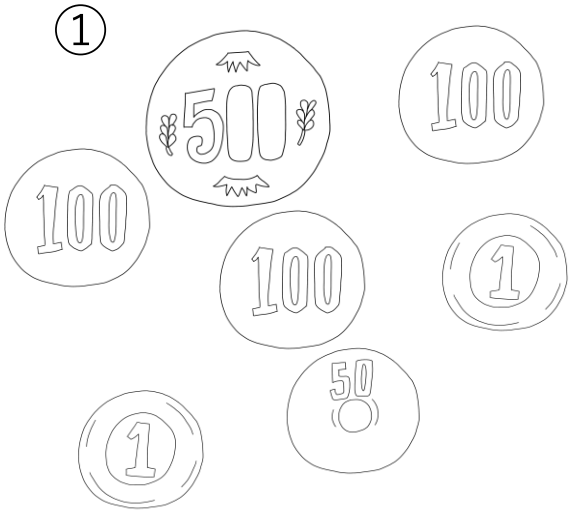

円

②

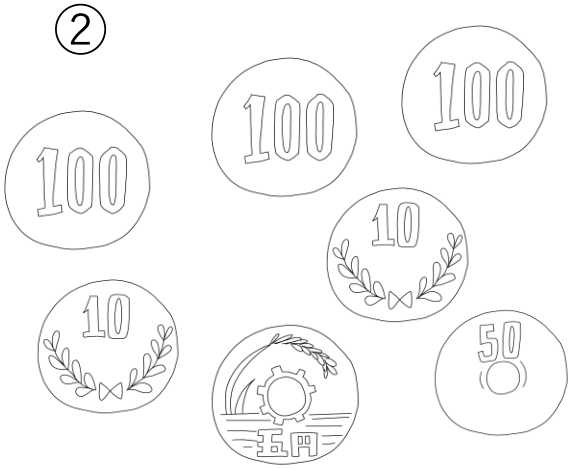

円

③

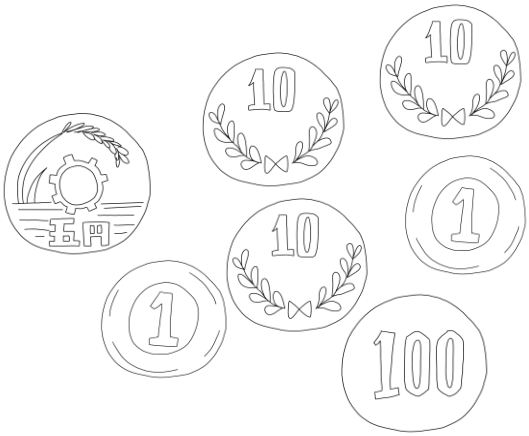

円

reha-print-station.com

日付　　年　　月　　日（　　）

問題　合計いくらになるでしょう？

①

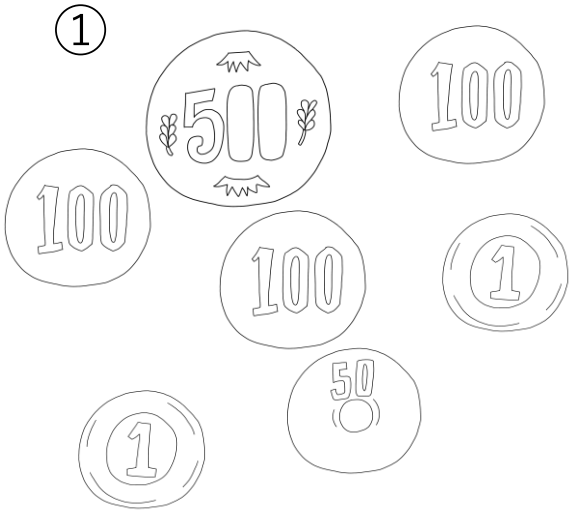

→ ８５２円

②

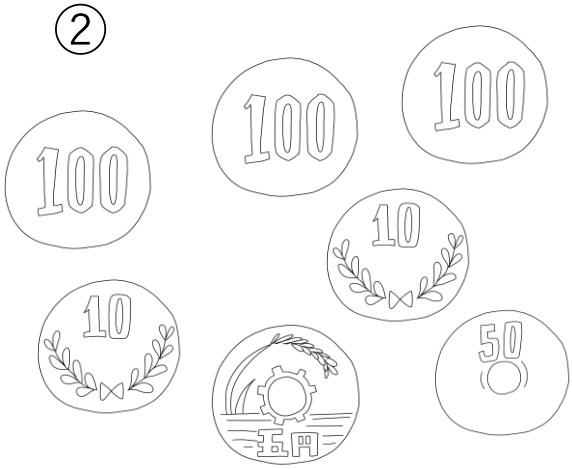

→ ３７５円

③

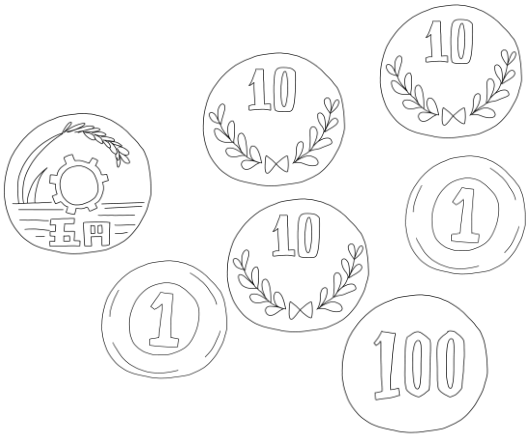

→ １２７円

脳トレ　いくらになるでしょう答え②

reha-print-station.com