日付　　年　　月　　日（　　）

問題　合計いくらになるでしょう？

①

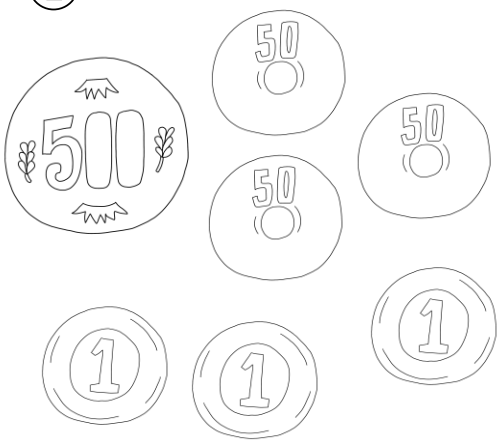

→ 円

②

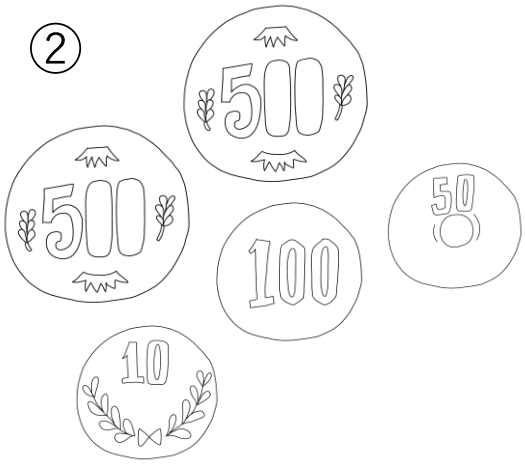

→ 円

③

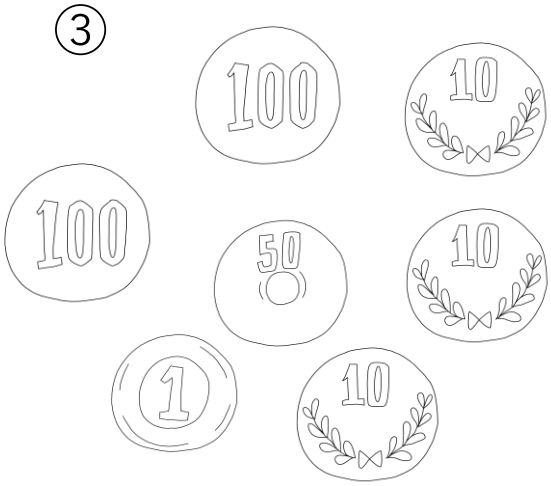

→ 円

reha-print-station.com

日付　　年　　月　　日（　　）

問題　合計いくらになるでしょう？

①

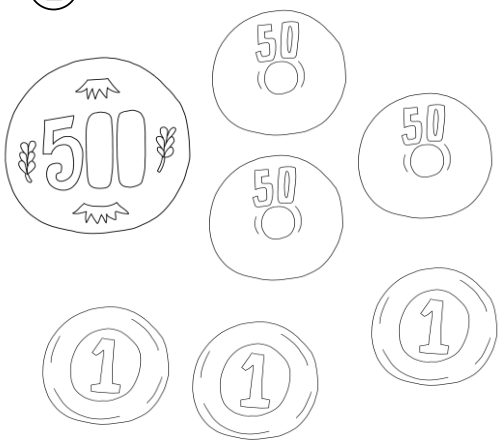

→ ６５３円

②

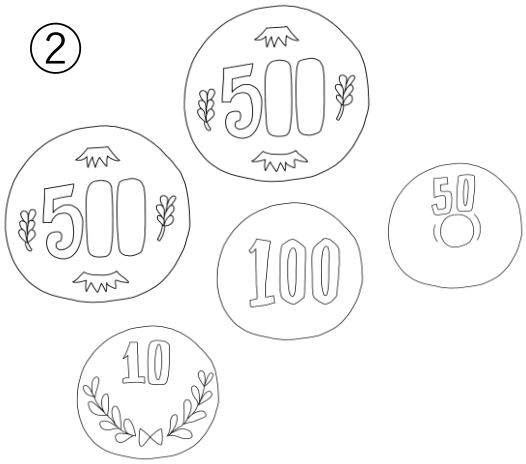

→ １１６０円

③

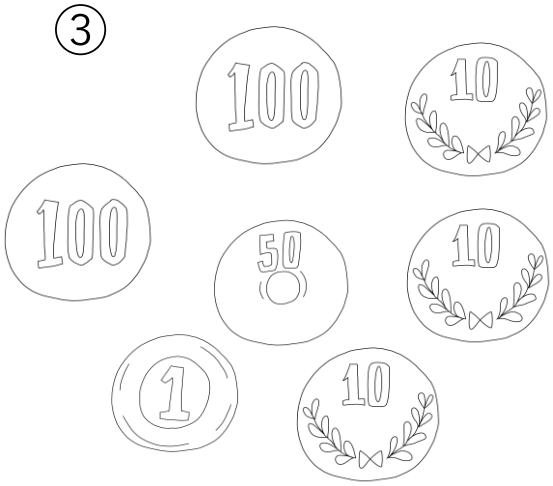

→ ２８１円

脳トレ　いくらになるでしょう答え③

reha-print-station.com